Adım Soyadım: Sınıfım: Numaram:

Simetrik Şekiller

Aşağıdaki şekiller tam ortadan eşit olacak şekilde ikiye katlandığında hangi şekillerin oluşabileceğini işaretleyiniz.

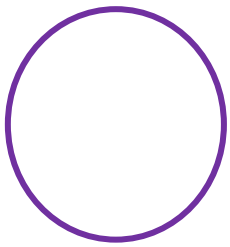	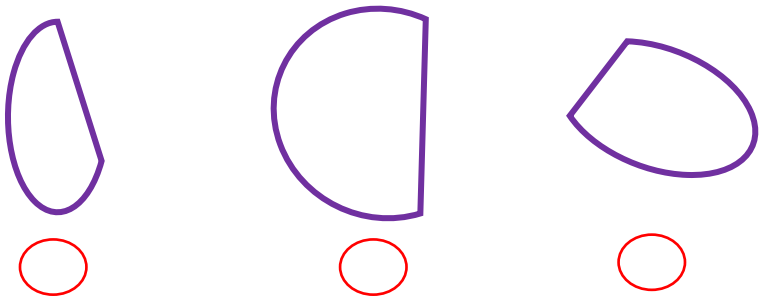
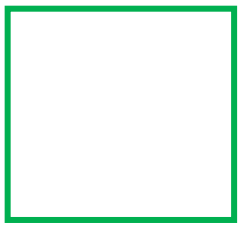	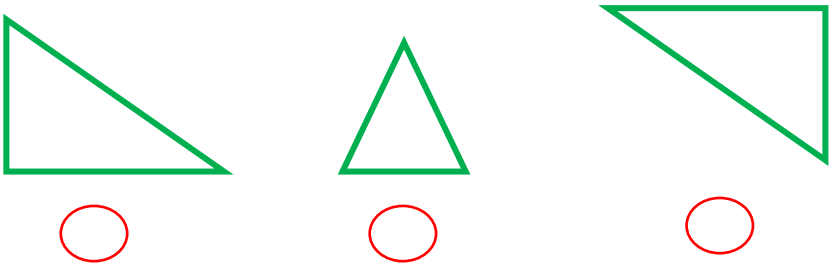
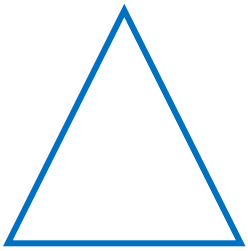	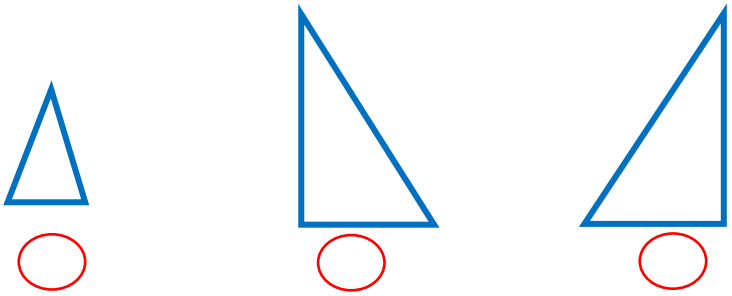
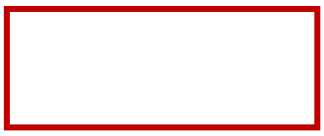	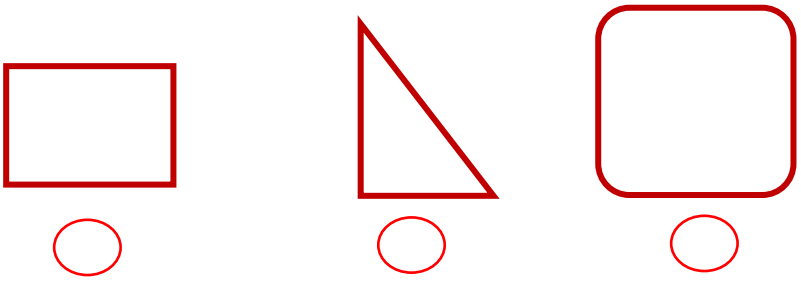
Buraya bir örnekte siz yapınız.	

Aşağıdaki şekiller ikiye katlandığında nasıl olacağını yanlarına çiziniz.

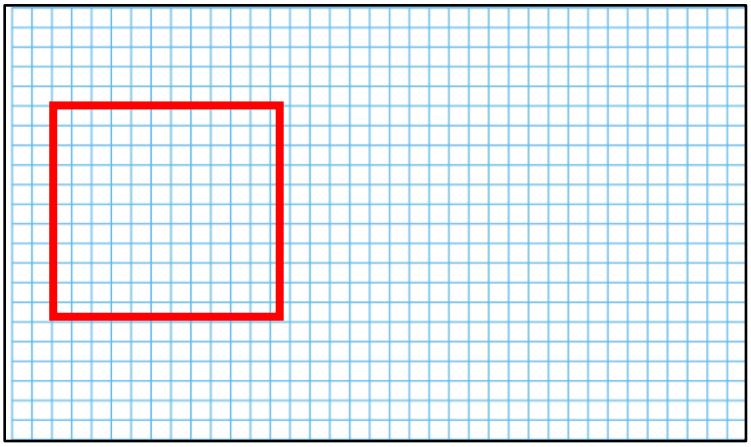

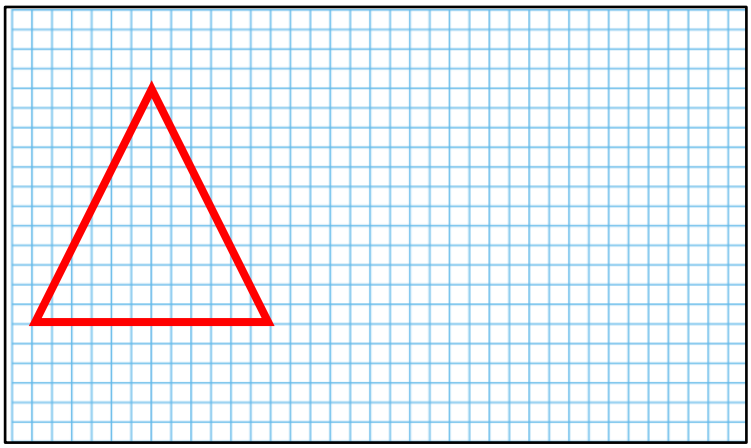

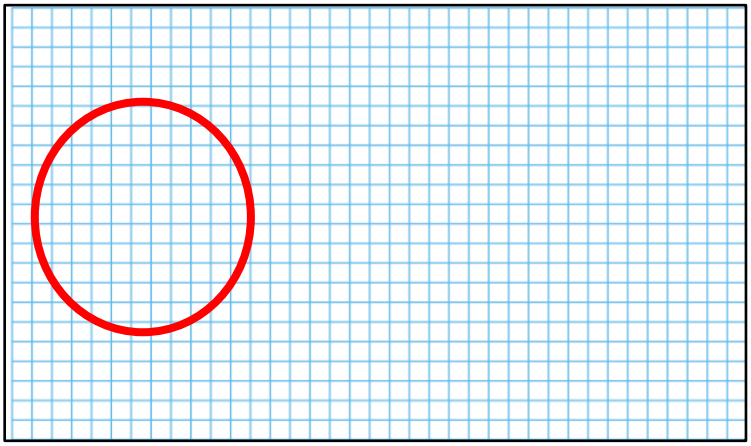

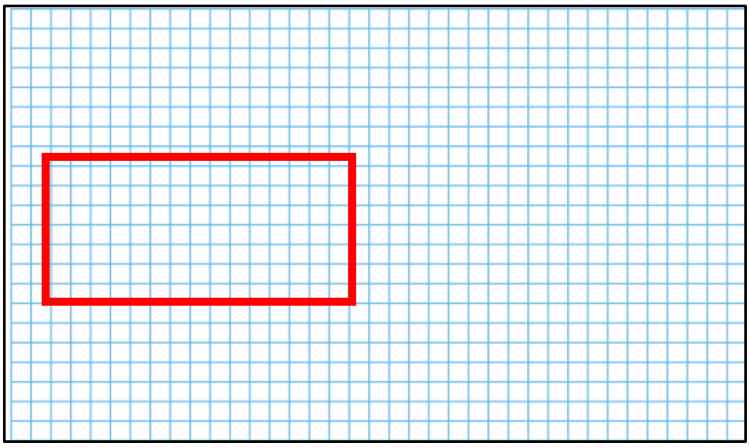

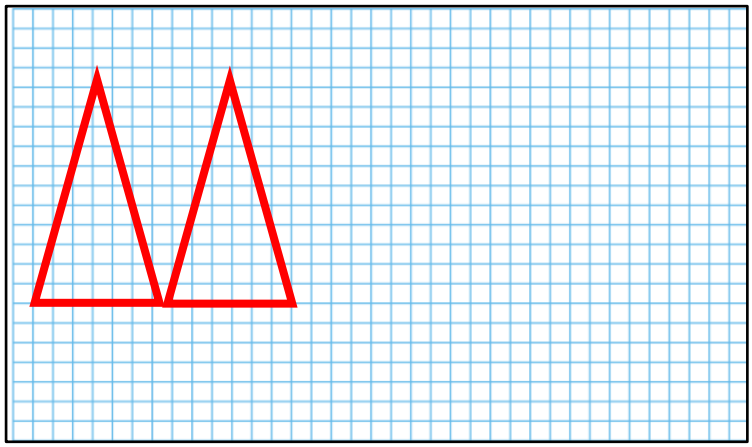

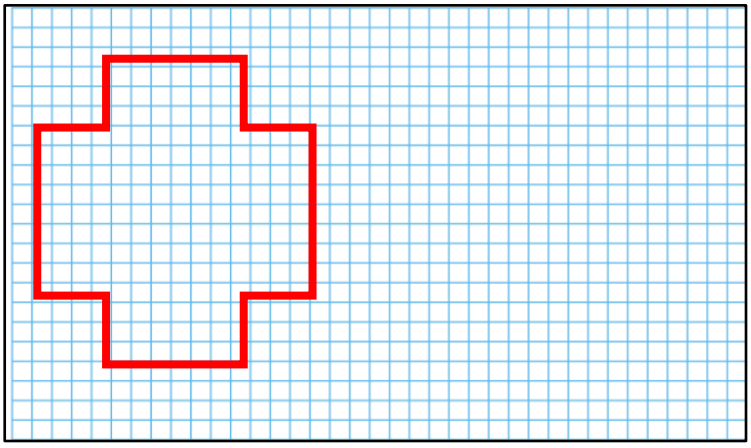

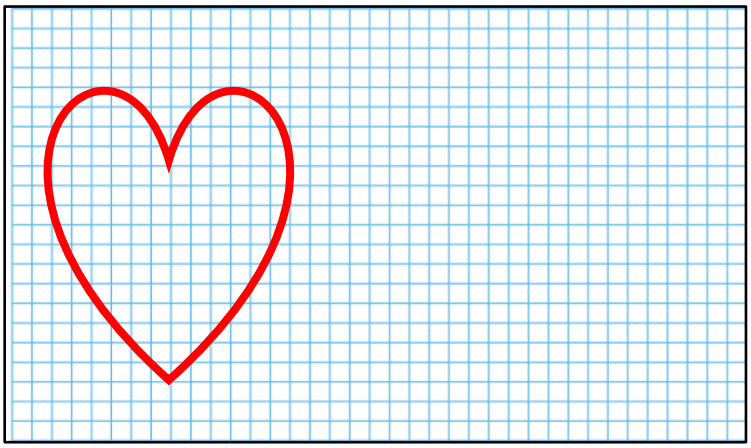

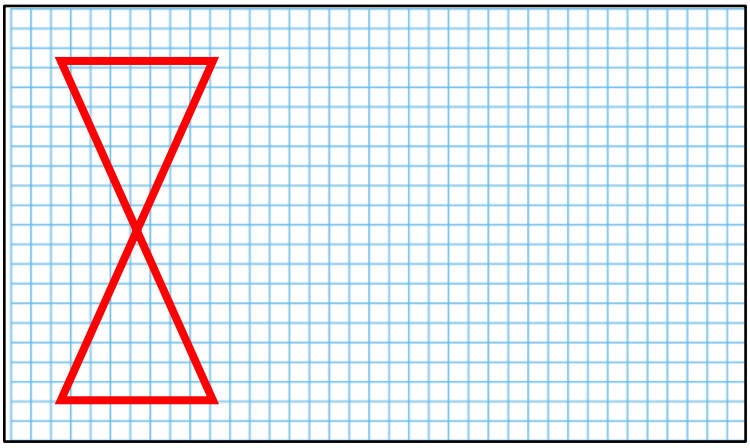

Aşağıdaki şekiller tam ortadan ikiye bölünmüştür. Şekilleri çizerek tamamlayınız.

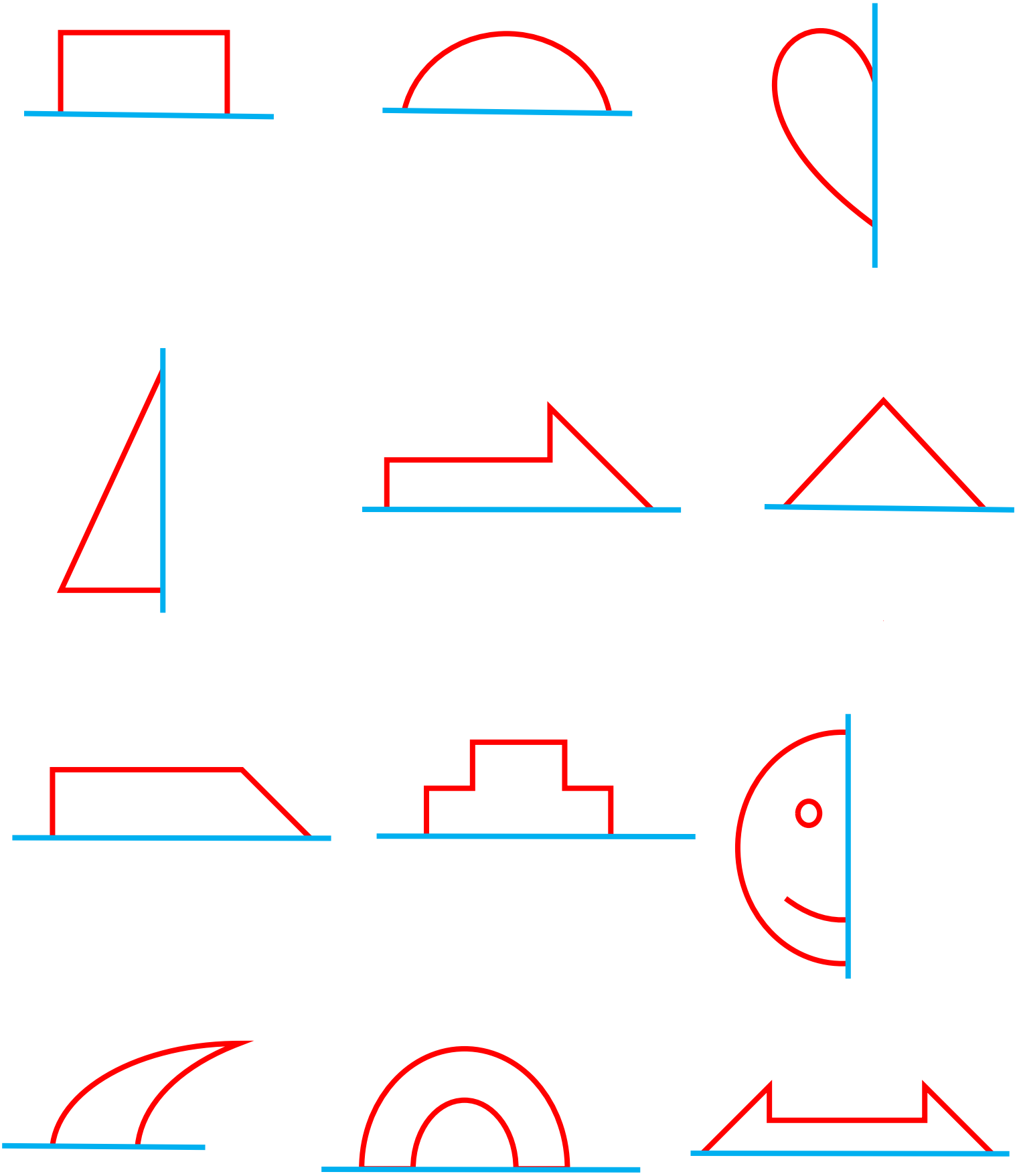